Multiplicando Decimales (Visualmente)

Nombre:

Usa el modelo visual para resolver cada problema.

1)

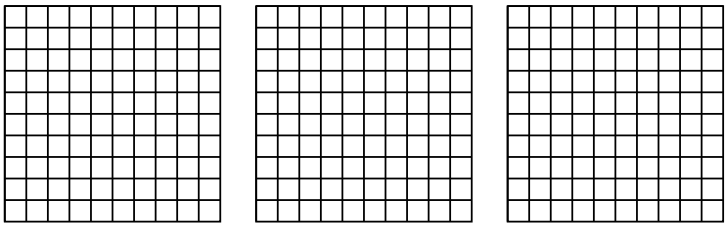

$3 \times 0.35 =$

2)

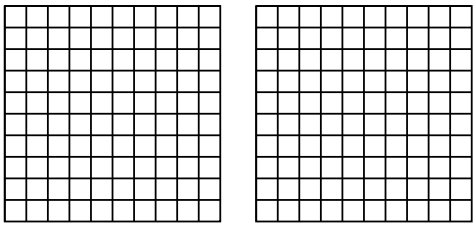

$2 \times 0.41 =$

3)

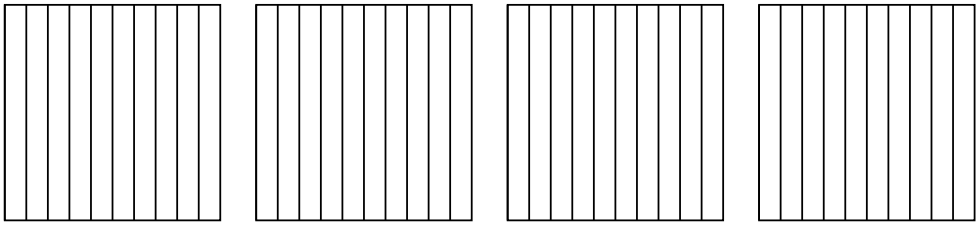

$4 \times 0.8 =$

4)

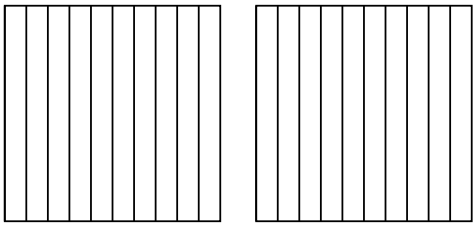

$2 \times 0.5 =$

5)

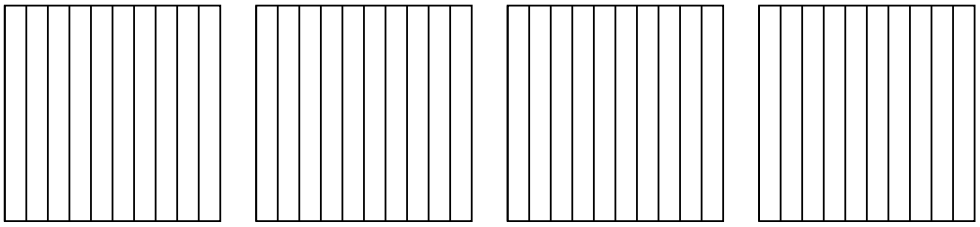

$4 \times 0.8 =$

6)

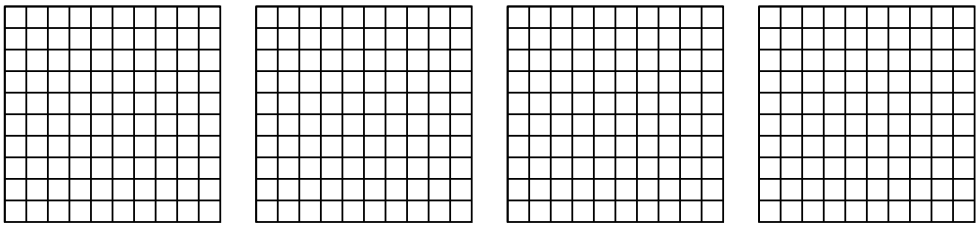

$4 \times 0.68 =$

Respuestas

1. _____
2. _____
3. _____
4. _____
5. _____
6. _____

1-6	83	67	50	33	17	0

Multiplicando Decimales (Visualmente) Nombre: **Clave De Respuestas**

Usa el modelo visual para resolver cada problema.

1)

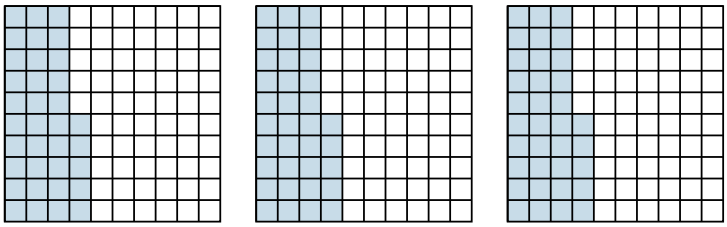

$3 \times 0.35 =$

2)

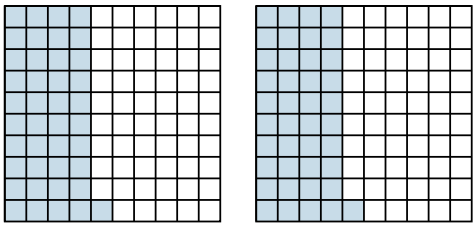

$2 \times 0.41 =$

3)

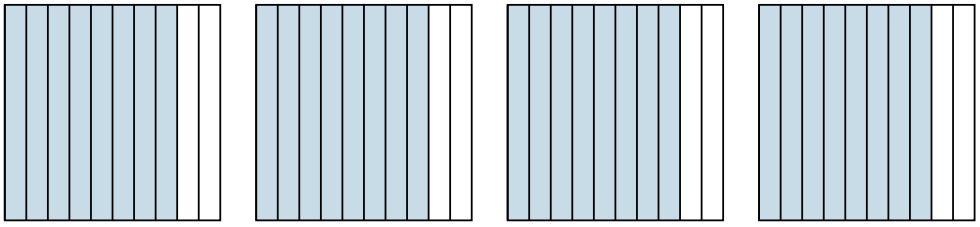

$4 \times 0.8 =$

4)

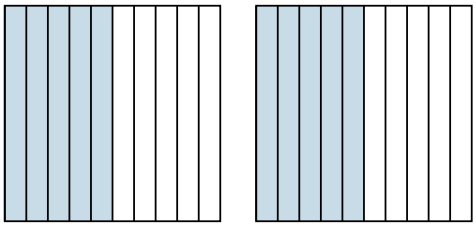

$2 \times 0.5 =$

5)

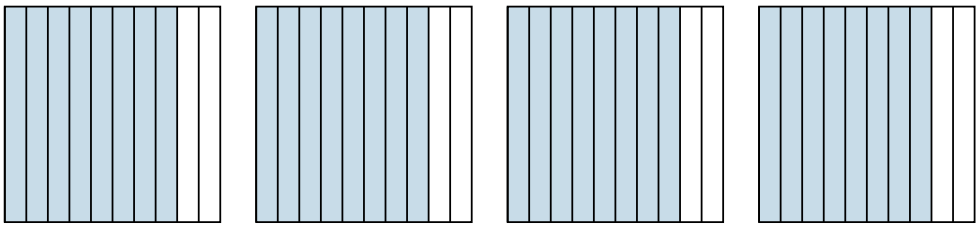

$4 \times 0.8 =$

6)

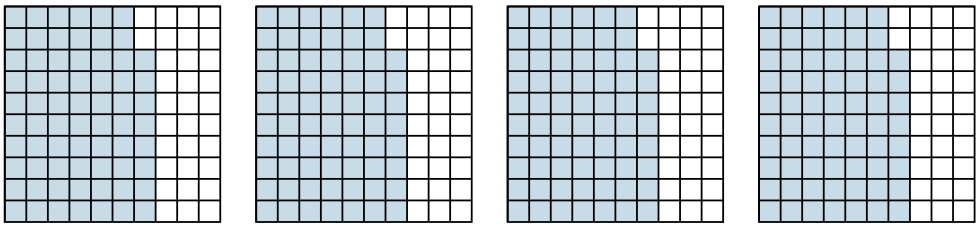

$4 \times 0.68 =$

Respuestas

1. $^{105}/_{100} = 1.05$
2. $^{82}/_{100} = 0.82$
3. $^{32}/_{10} = 3.2$
4. $^{10}/_{10} = 1$
5. $^{32}/_{10} = 3.2$
6. $^{272}/_{100} = 2.72$

1-6	83	67	50	33	17	0

Usa el modelo visual para resolver cada problema.

1)

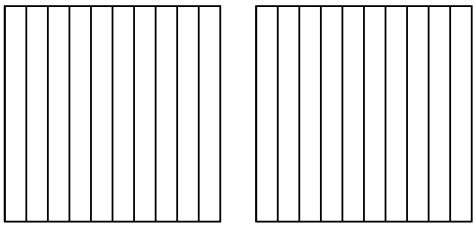

$2 \times 0.9 =$

2)

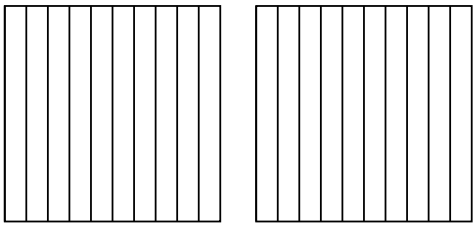

$2 \times 0.3 =$

3)

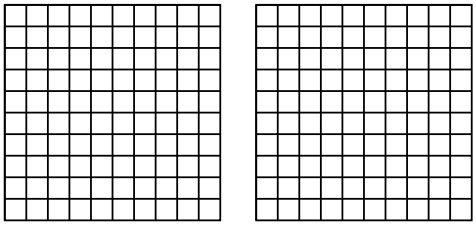

$2 \times 0.46 =$

4)

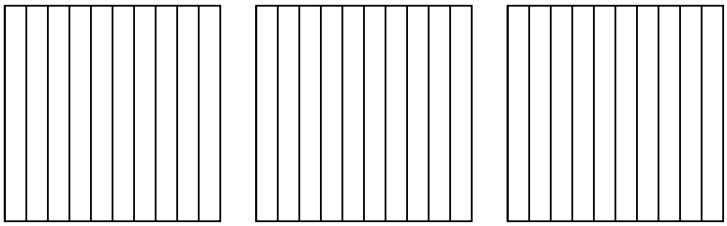

$3 \times 0.2 =$

5)

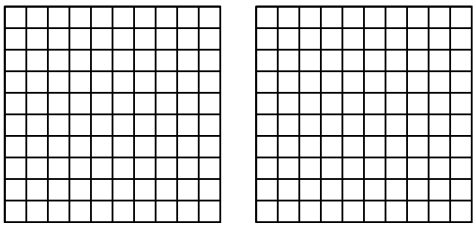

$2 \times 0.96 =$

6)

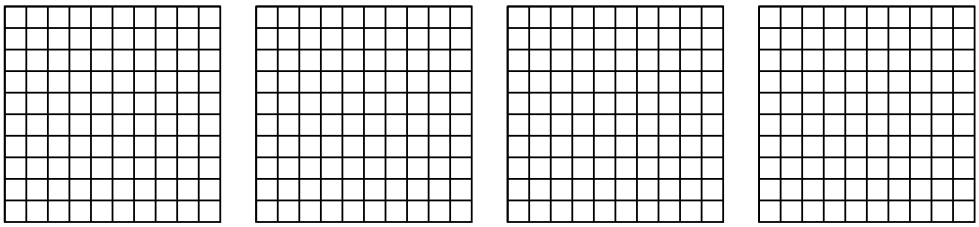

$4 \times 0.30 =$

Respuestas

1. _____
2. _____
3. _____
4. _____
5. _____
6. _____

1-6	83	67	50	33	17	0

Usa el modelo visual para resolver cada problema.

1)

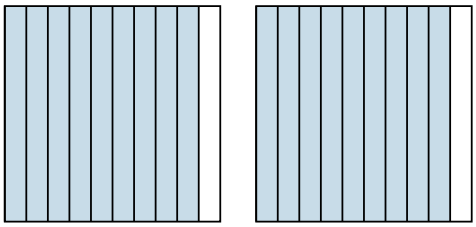

$2 \times 0.9 =$

2)

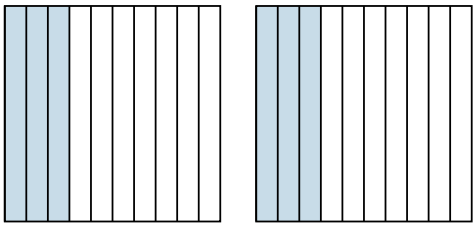

$2 \times 0.3 =$

3)

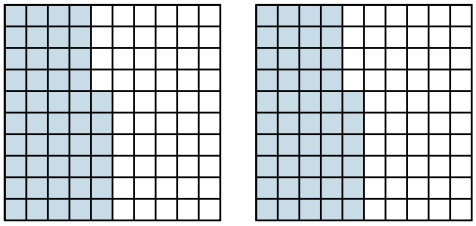

$2 \times 0.46 =$

4)

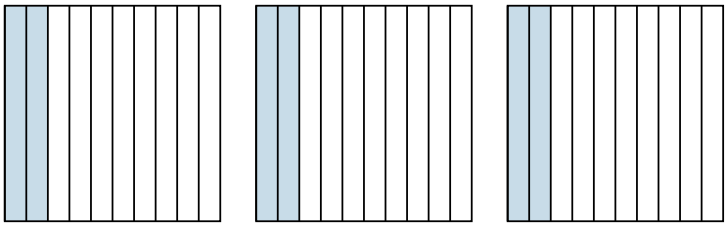

$3 \times 0.2 =$

5)

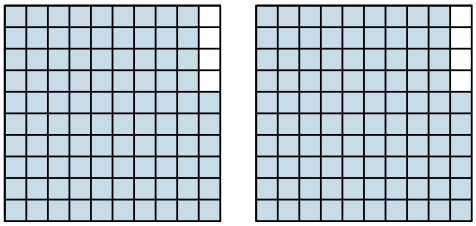

$2 \times 0.96 =$

6)

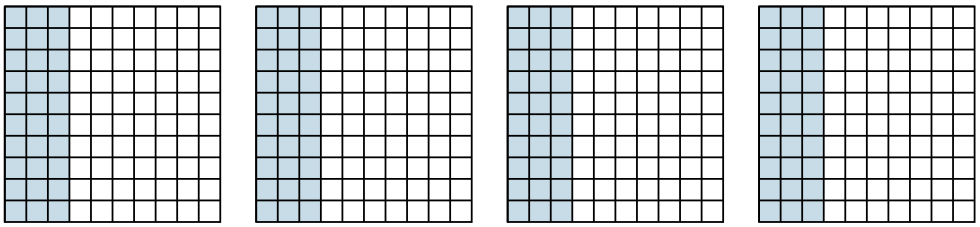

$4 \times 0.30 =$

Respuestas

1. $^{18}/_{10} = 1.8$
2. $^{6}/_{10} = 0.6$
3. $^{92}/_{100} = 0.92$
4. $^{6}/_{10} = 0.6$
5. $^{192}/_{100} = 1.92$
6. $^{120}/_{100} = 1.2$

1-6	83	67	50	33	17	0

Usa el modelo visual para resolver cada problema.

1)

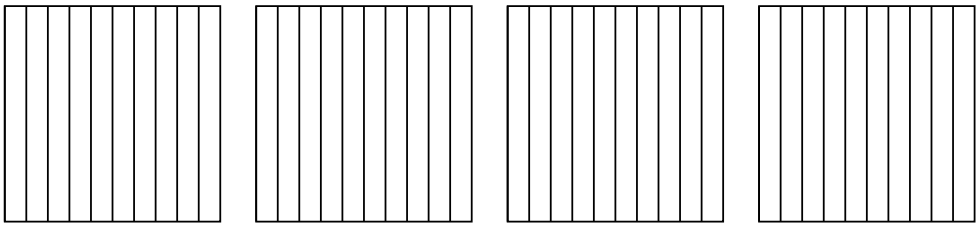

$4 \times 0.5 =$

2)

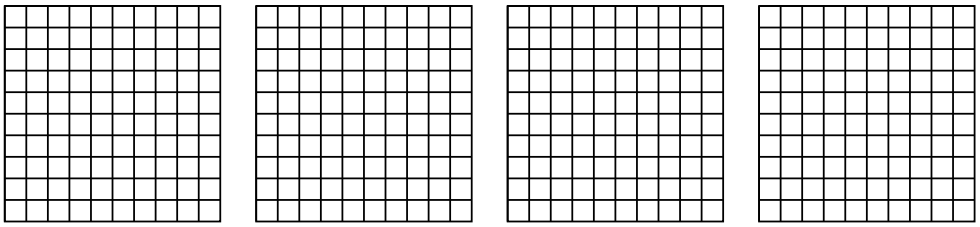

$4 \times 0.92 =$

3)

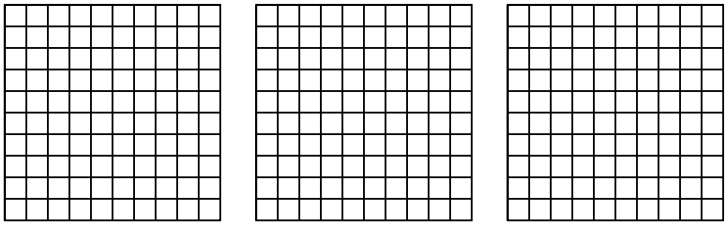

$3 \times 0.36 =$

4)

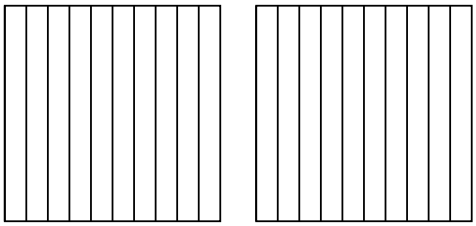

$2 \times 0.2 =$

5)

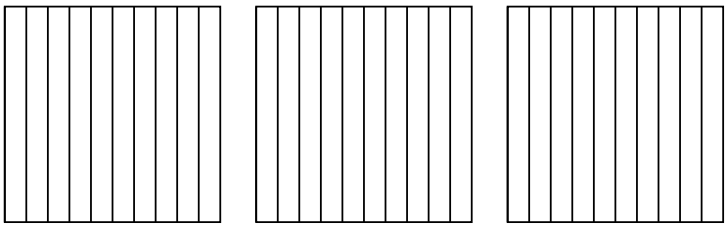

$3 \times 0.6 =$

6)

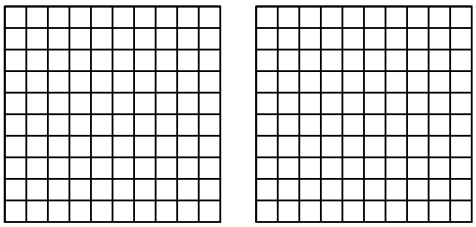

$2 \times 0.44 =$

Respuestas

1. _____
2. _____
3. _____
4. _____
5. _____
6. _____

1-6	83	67	50	33	17	0

Multiplicando Decimales (Visualmente) Nombre: **Clave De Respuestas**

Usa el modelo visual para resolver cada problema.

1)

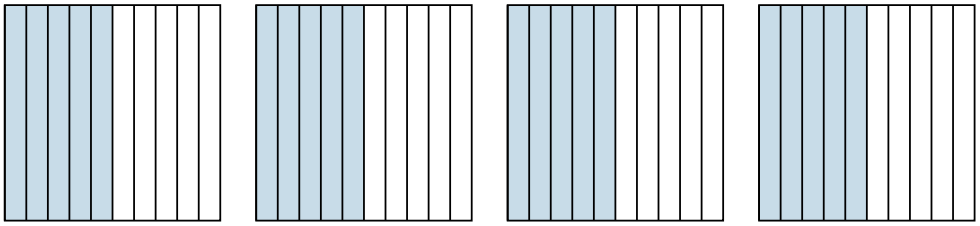

$4 \times 0.5 =$

2)

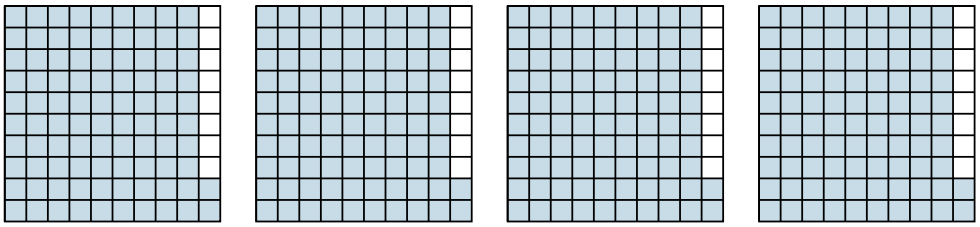

$4 \times 0.92 =$

3)

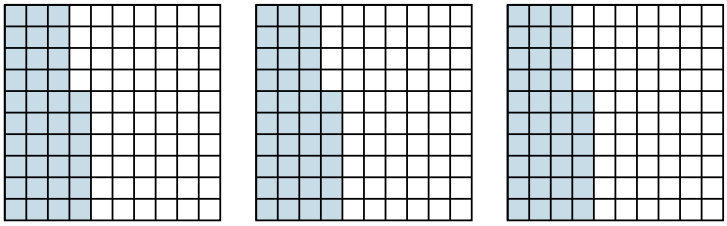

$3 \times 0.36 =$

4)

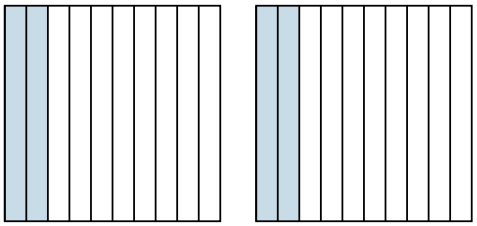

$2 \times 0.2 =$

5)

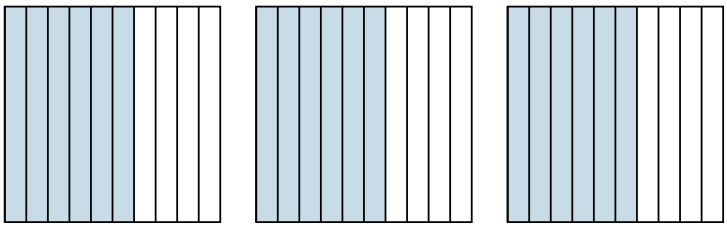

$3 \times 0.6 =$

6)

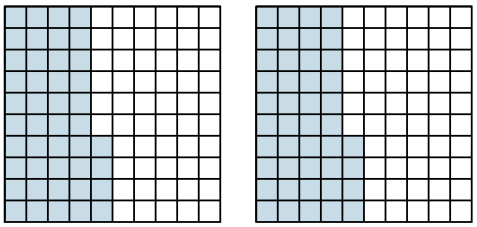

$2 \times 0.44 =$

Respuestas

1. $^{20}/_{10} = 2$
2. $^{368}/_{100} = 3.68$
3. $^{108}/_{100} = 1.08$
4. $^{4}/_{10} = 0.4$
5. $^{18}/_{10} = 1.8$
6. $^{88}/_{100} = 0.88$

1-6	83	67	50	33	17	0

Multiplicando Decimales (Visualmente) Nombre:

Usa el modelo visual para resolver cada problema.

1)

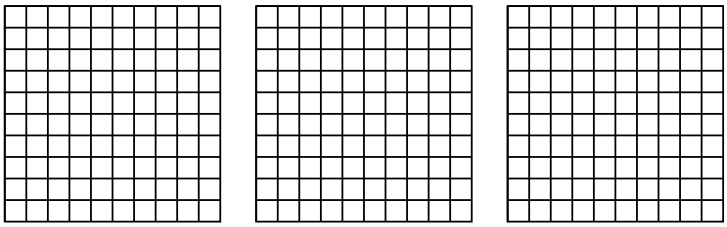

$3 \times 0.71 =$

2)

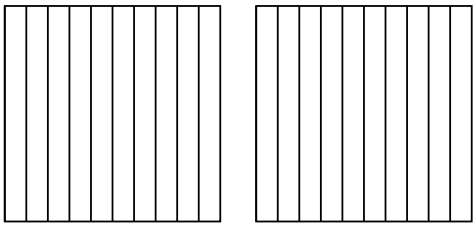

$2 \times 0.3 =$

3)

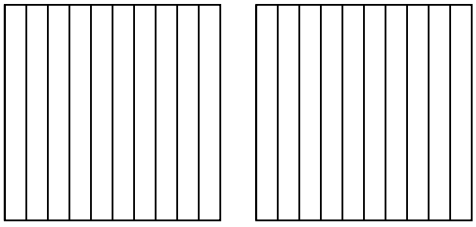

$2 \times 0.4 =$

4)

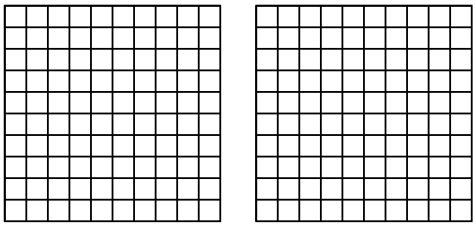

$2 \times 0.36 =$

5)

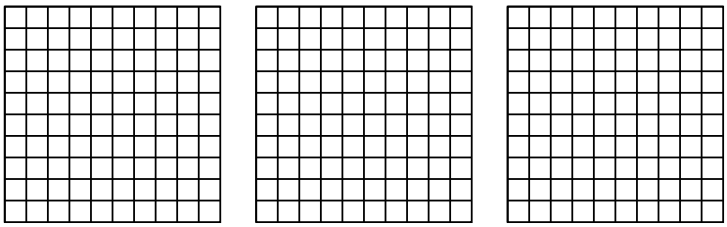

$3 \times 0.40 =$

6)

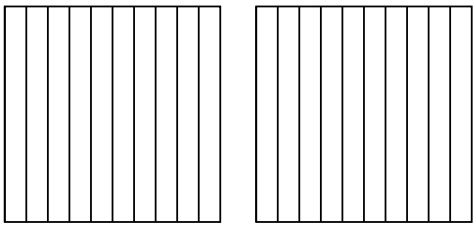

$2 \times 0.8 =$

Respuestas

1. _____
2. _____
3. _____
4. _____
5. _____
6. _____

1-6	83	67	50	33	17	0

Usa el modelo visual para resolver cada problema.

1)

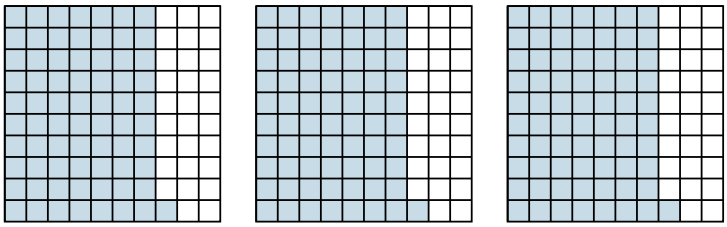

$3 \times 0.71 =$

2)

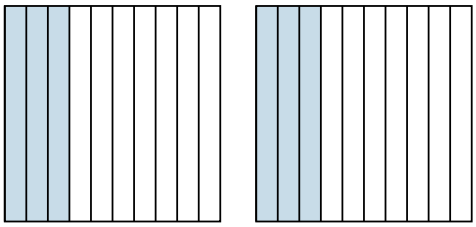

$2 \times 0.3 =$

3)

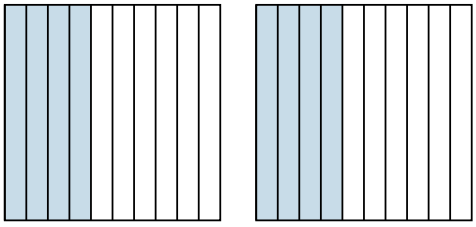

$2 \times 0.4 =$

4)

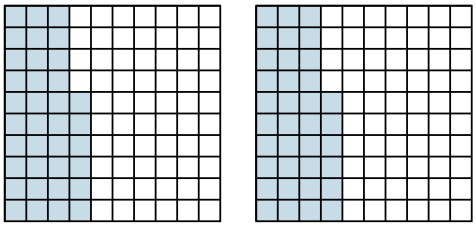

$2 \times 0.36 =$

5)

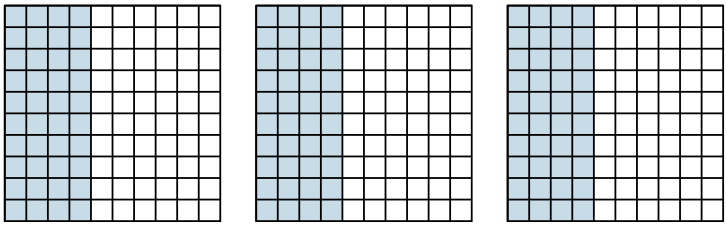

$3 \times 0.40 =$

6)

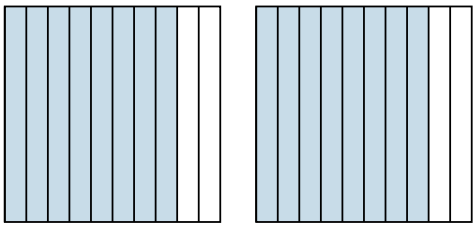

$2 \times 0.8 =$

Respuestas

1. $^{213}/_{100} = 2.13$
2. $^{6}/_{10} = 0.6$
3. $^{8}/_{10} = 0.8$
4. $^{72}/_{100} = 0.72$
5. $^{120}/_{100} = 1.2$
6. $^{16}/_{10} = 1.6$

1-6	83	67	50	33	17	0

Multiplicando Decimales (Visualmente) Nombre:

Usa el modelo visual para resolver cada problema.

1)

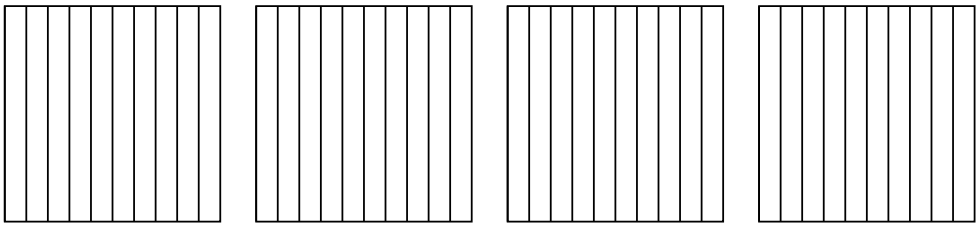

$4 \times 0.9 =$

2)

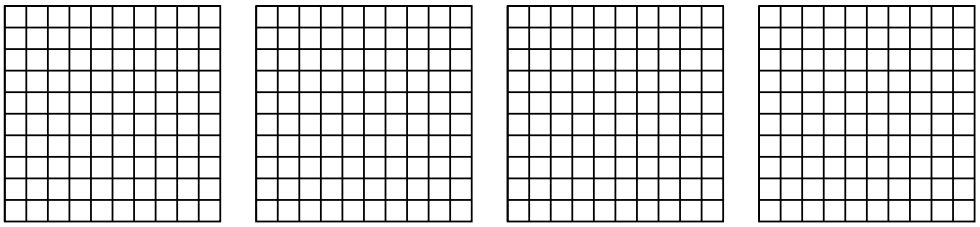

$4 \times 0.39 =$

3)

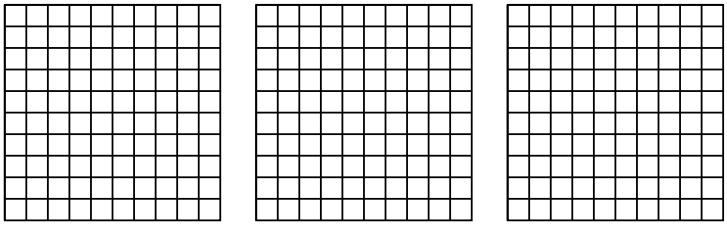

$3 \times 0.54 =$

4)

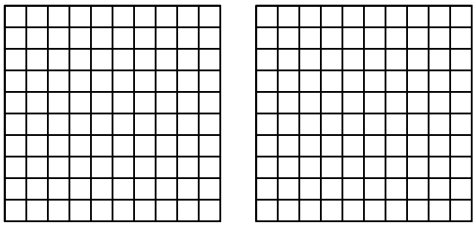

$2 \times 0.79 =$

5)

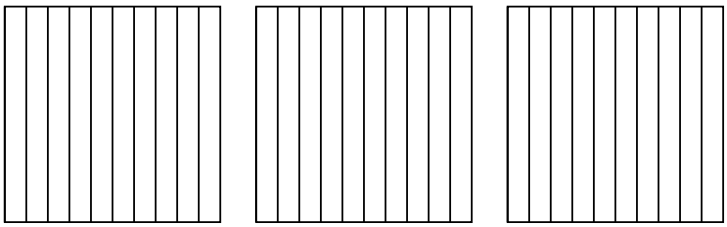

$3 \times 0.2 =$

6)

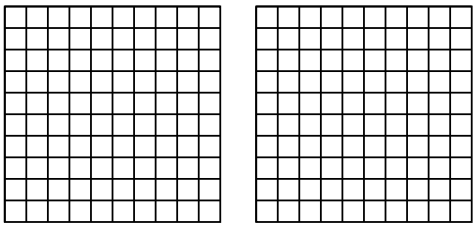

$2 \times 0.23 =$

Respuestas

1. _____
2. _____
3. _____
4. _____
5. _____
6. _____

1-6	83	67	50	33	17	0

Usa el modelo visual para resolver cada problema.

1)

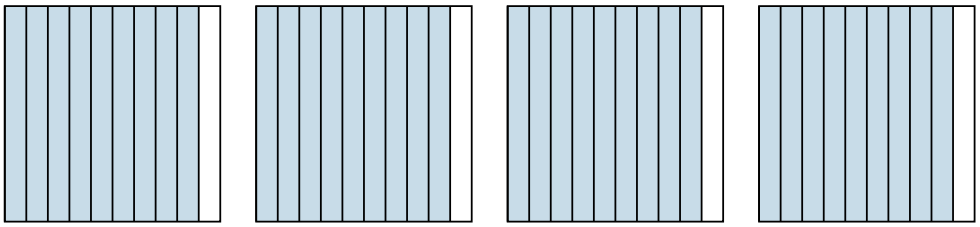

$4 \times 0.9 =$

2)

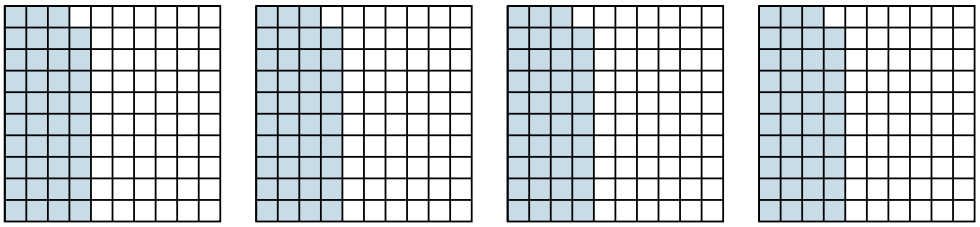

$4 \times 0.39 =$

3)

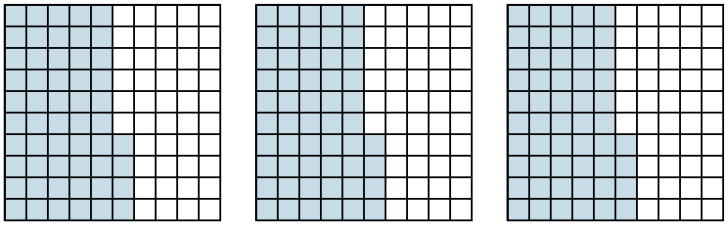

$3 \times 0.54 =$

4)

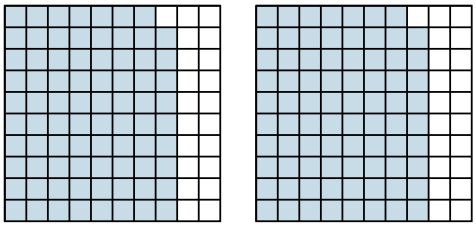

$2 \times 0.79 =$

5)

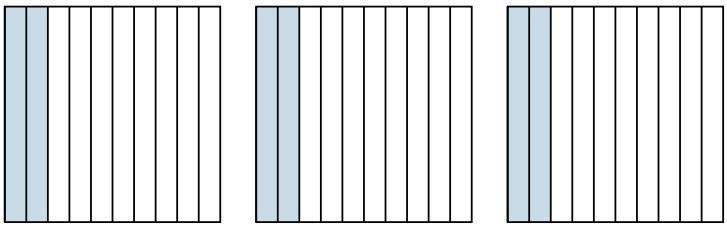

$3 \times 0.2 =$

6)

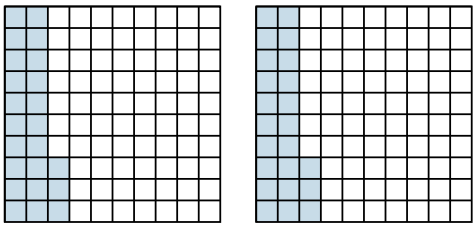

$2 \times 0.23 =$

Respuestas

1. $^{36}/_{10} = 3.6$
2. $^{156}/_{100} = 1.56$
3. $^{162}/_{100} = 1.62$
4. $^{158}/_{100} = 1.58$
5. $^{6}/_{10} = 0.6$
6. $^{46}/_{100} = 0.46$

1-6	83	67	50	33	17	0

Usa el modelo visual para resolver cada problema.

1)

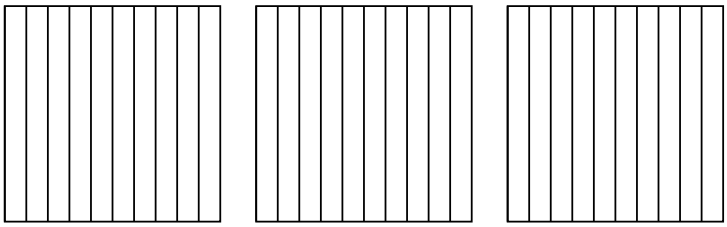

$3 \times 0.6 =$

2)

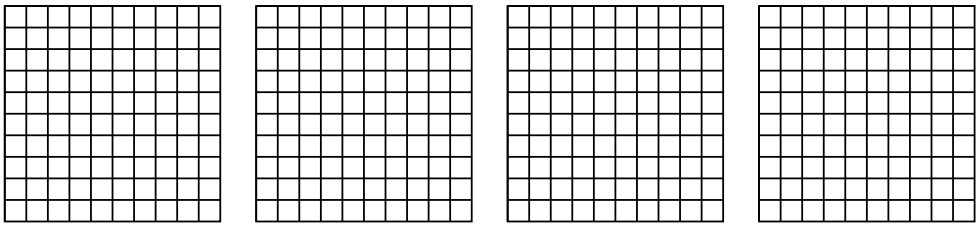

$4 \times 0.69 =$

3)

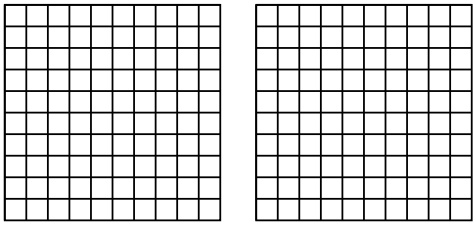

$2 \times 0.97 =$

4)

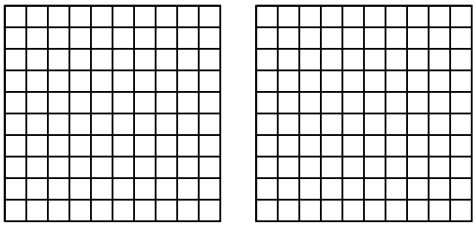

$2 \times 0.75 =$

5)

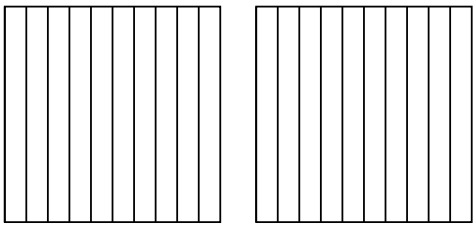

$2 \times 0.3 =$

6)

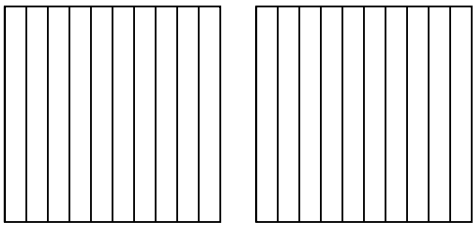

$2 \times 0.2 =$

Respuestas

1. _____
2. _____
3. _____
4. _____
5. _____
6. _____

1-6	83	67	50	33	17	0

Usa el modelo visual para resolver cada problema.

1)

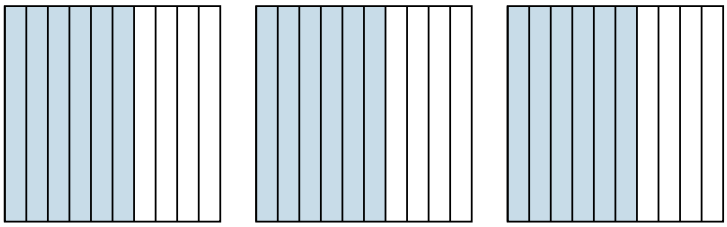

$3 \times 0.6 =$

2)

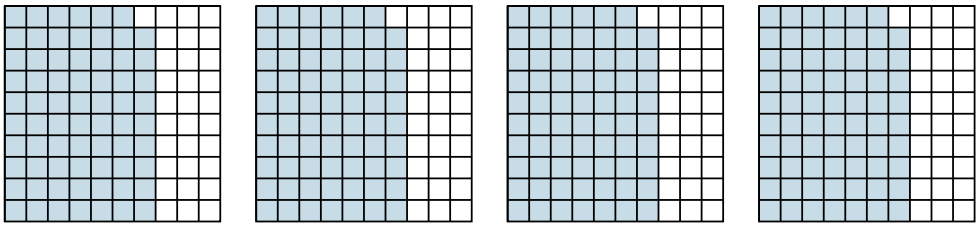

$4 \times 0.69 =$

3)

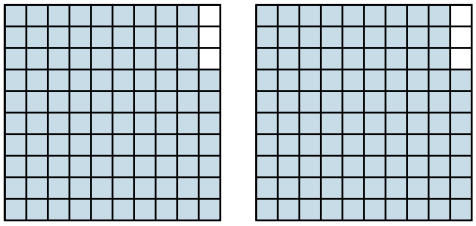

$2 \times 0.97 =$

4)

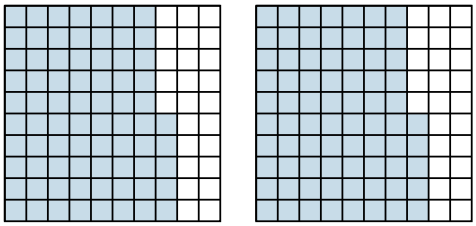

$2 \times 0.75 =$

5)

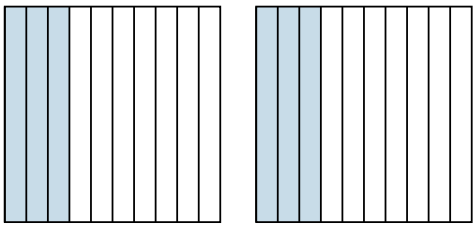

$2 \times 0.3 =$

6)

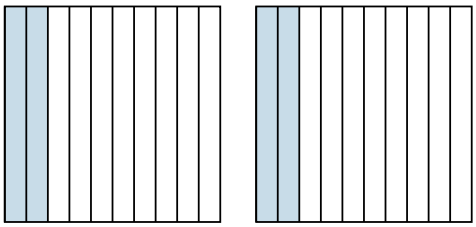

$2 \times 0.2 =$

Respuestas

1. $^{18}/_{10} = 1.8$
2. $^{276}/_{100} = 2.76$
3. $^{194}/_{100} = 1.94$
4. $^{150}/_{100} = 1.5$
5. $^{6}/_{10} = 0.6$
6. $^{4}/_{10} = 0.4$

1-6	83	67	50	33	17	0

Multiplicando Decimales (Visualmente) Nombre:

Usa el modelo visual para resolver cada problema.

1)

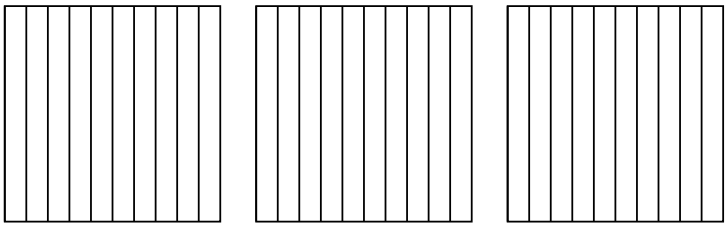

$3 \times 0.7 =$

2)

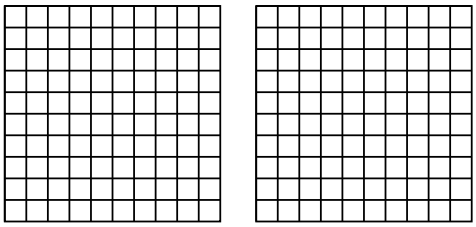

$2 \times 0.68 =$

3)

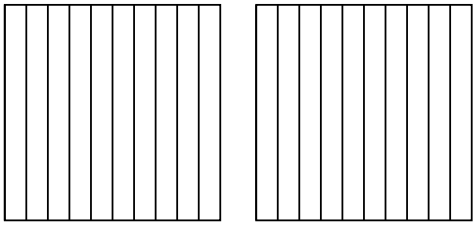

$2 \times 0.4 =$

4)

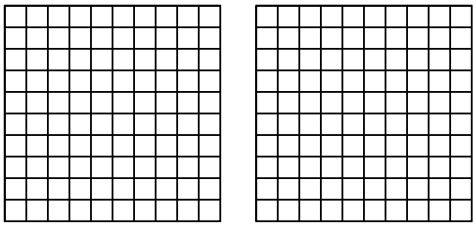

$2 \times 0.81 =$

5)

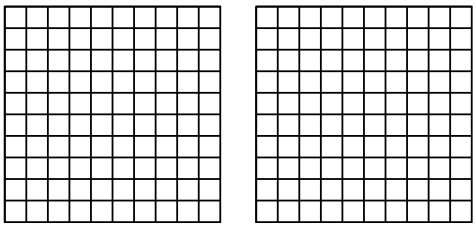

$2 \times 0.25 =$

6)

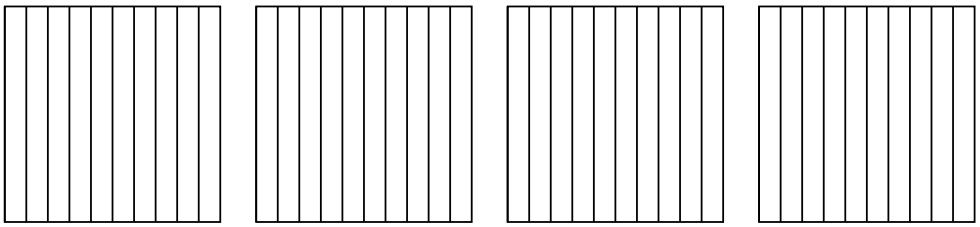

$4 \times 0.8 =$

Respuestas

1. _____
2. _____
3. _____
4. _____
5. _____
6. _____

1-6	83	67	50	33	17	0

Usa el modelo visual para resolver cada problema.

1)

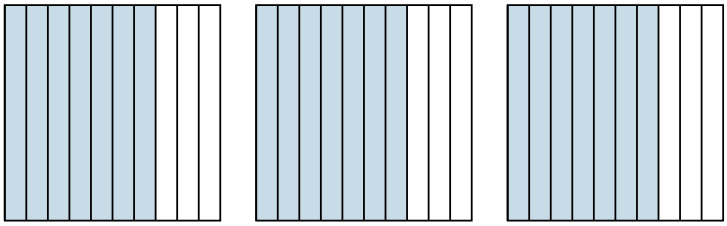

$3 \times 0.7 =$

2)

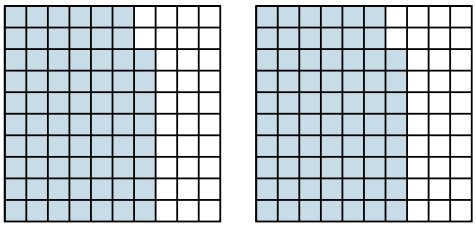

$2 \times 0.68 =$

3)

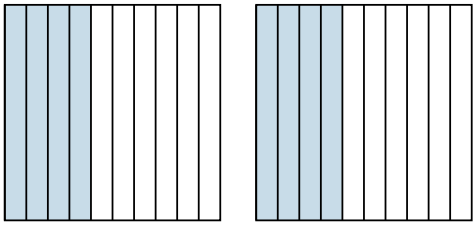

$2 \times 0.4 =$

4)

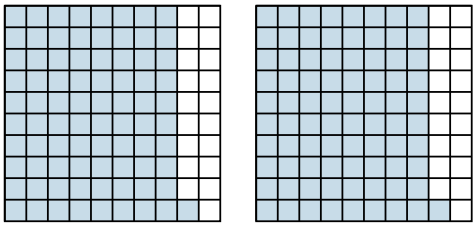

$2 \times 0.81 =$

5)

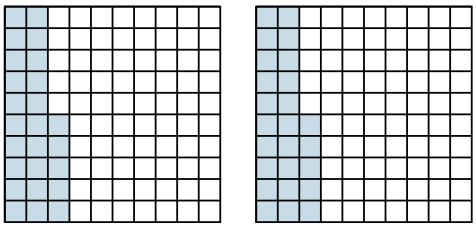

$2 \times 0.25 =$

6)

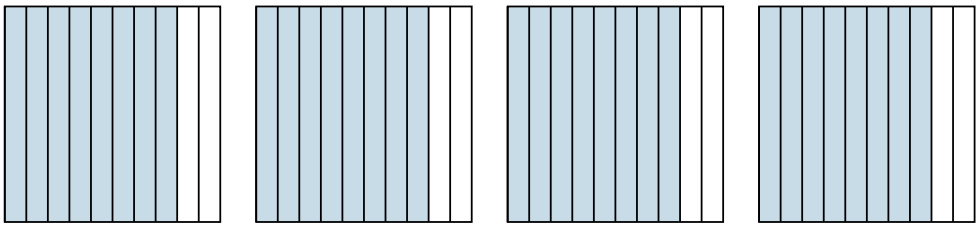

$4 \times 0.8 =$

Respuestas

1. $^{21}/_{10} = 2.1$
2. $^{136}/_{100} = 1.36$
3. $^{8}/_{10} = 0.8$
4. $^{162}/_{100} = 1.62$
5. $^{50}/_{100} = 0.5$
6. $^{32}/_{10} = 3.2$

1-6	83	67	50	33	17	0

Usa el modelo visual para resolver cada problema.

1)

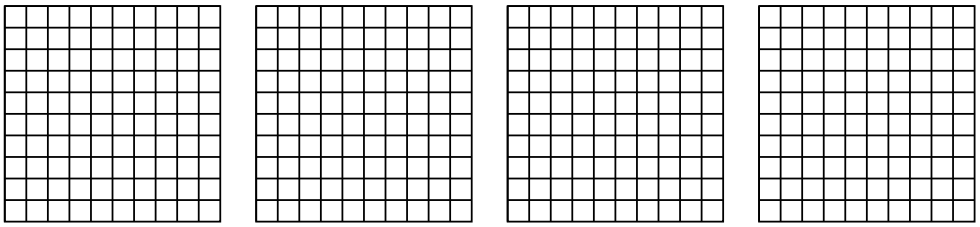

$4 \times 0.51 =$

2)

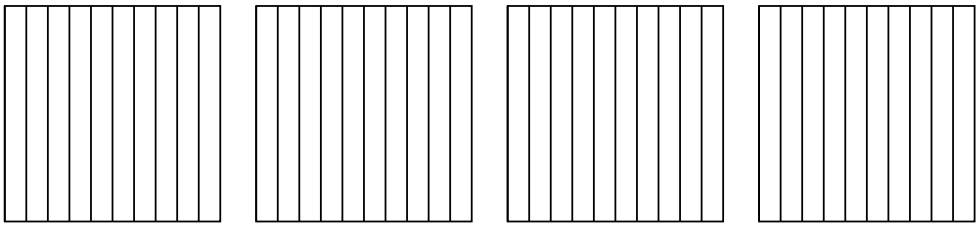

$4 \times 0.2 =$

3)

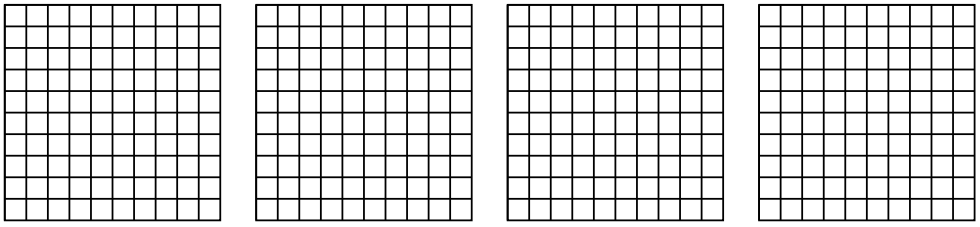

$4 \times 0.74 =$

4)

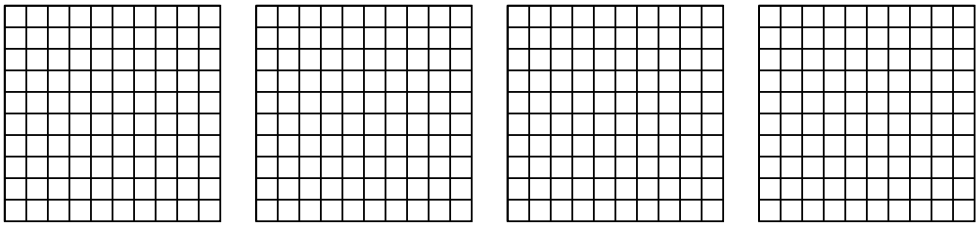

$4 \times 0.68 =$

5)

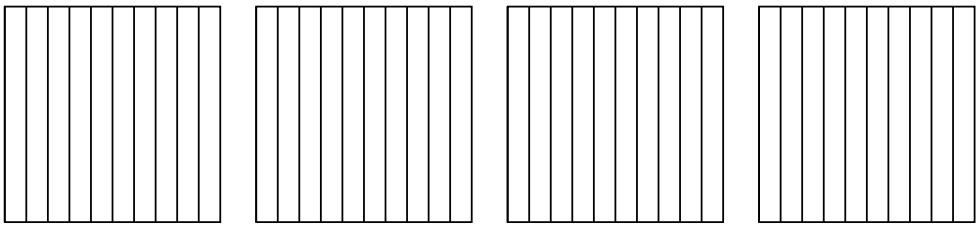

$4 \times 0.6 =$

6)

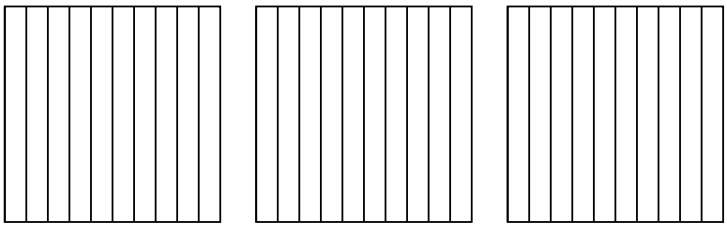

$3 \times 0.3 =$

Respuestas

1. _____
2. _____
3. _____
4. _____
5. _____
6. _____

1-6	83	67	50	33	17	0

Usa el modelo visual para resolver cada problema.

1)

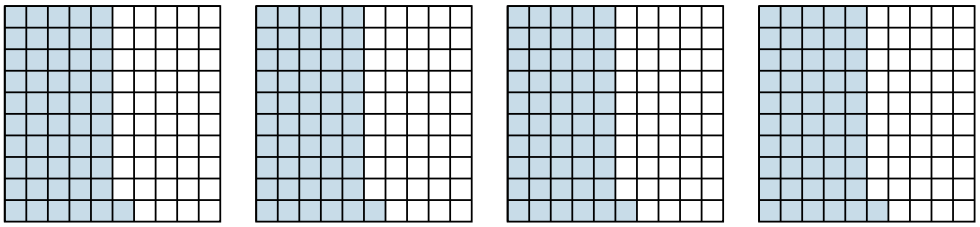

$4 \times 0.51 =$

2)

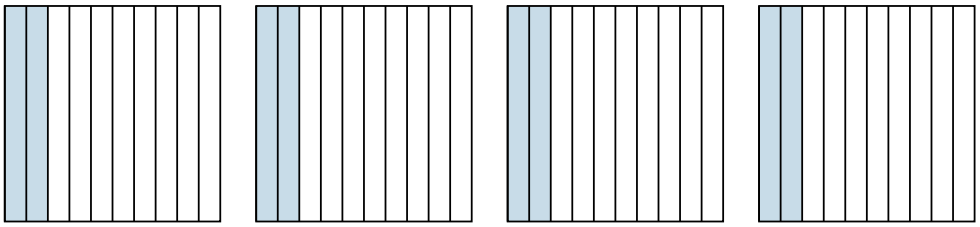

$4 \times 0.2 =$

3)

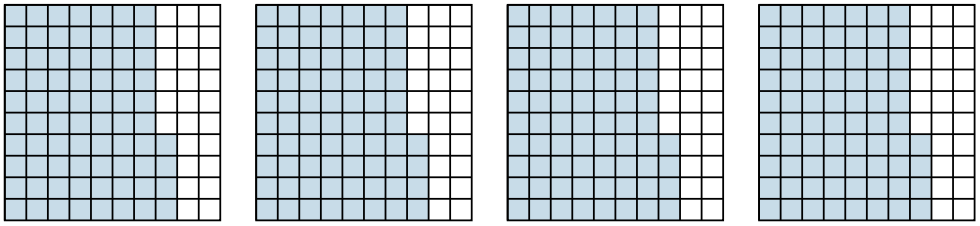

$4 \times 0.74 =$

4)

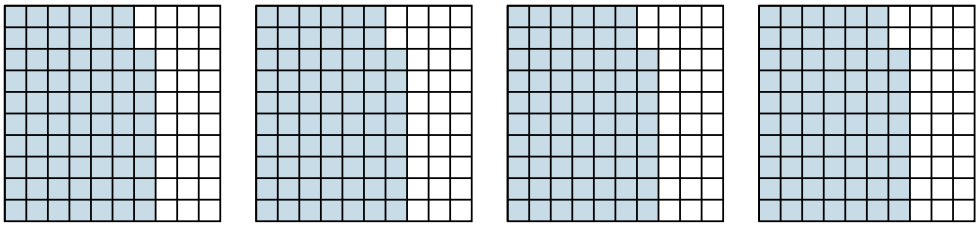

$4 \times 0.68 =$

5)

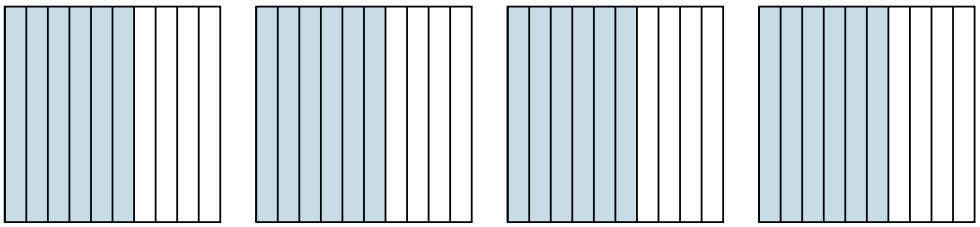

$4 \times 0.6 =$

6)

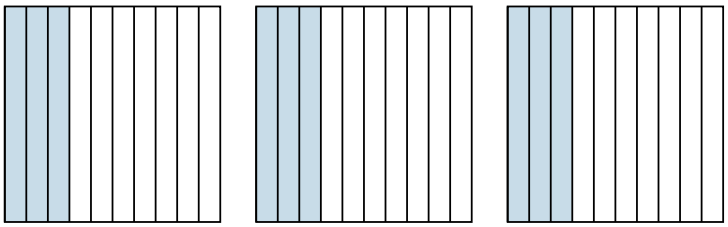

$3 \times 0.3 =$

Respuestas

1. $^{204}/_{100} = 2.04$
2. $^{8}/_{10} = 0.8$
3. $^{296}/_{100} = 2.96$
4. $^{272}/_{100} = 2.72$
5. $^{24}/_{10} = 2.4$
6. $^{9}/_{10} = 0.9$

1-6	83	67	50	33	17	0

Usa el modelo visual para resolver cada problema.

1)

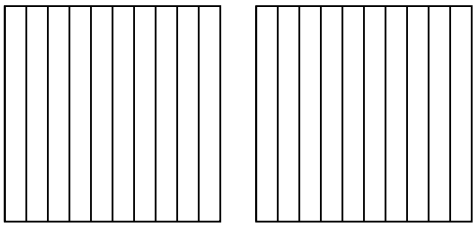

$2 \times 0.7 =$

2)

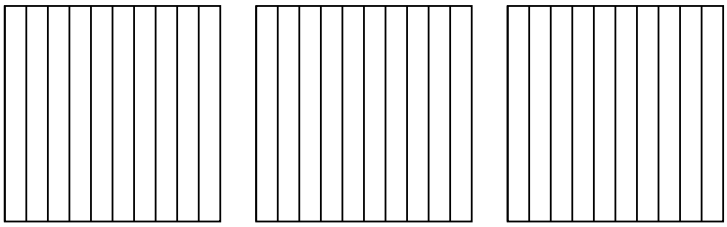

$3 \times 0.5 =$

3)

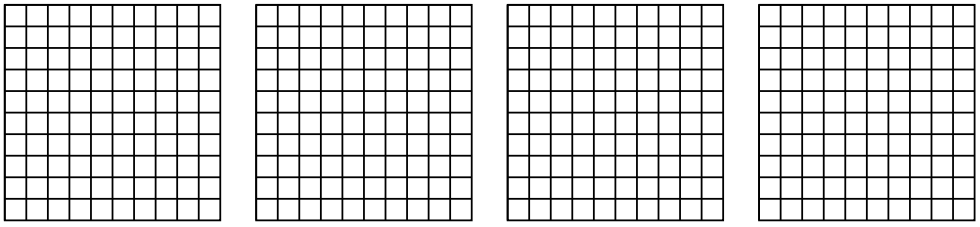

$4 \times 0.92 =$

4)

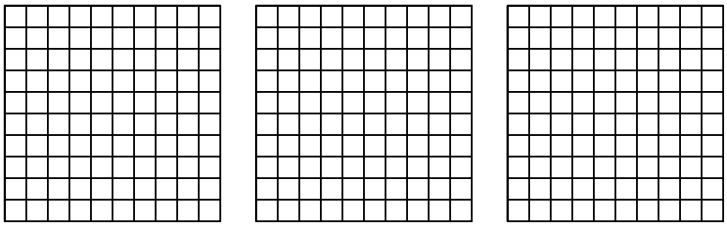

$3 \times 0.73 =$

5)

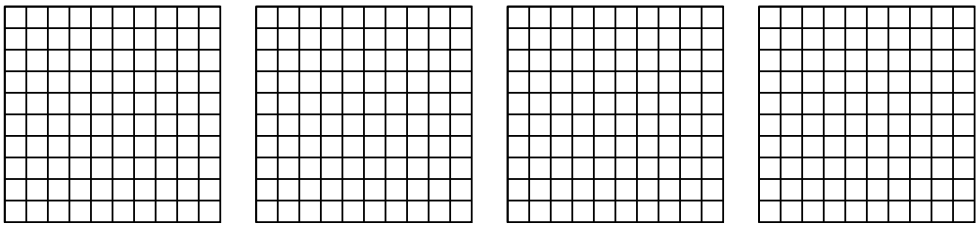

$4 \times 0.20 =$

6)

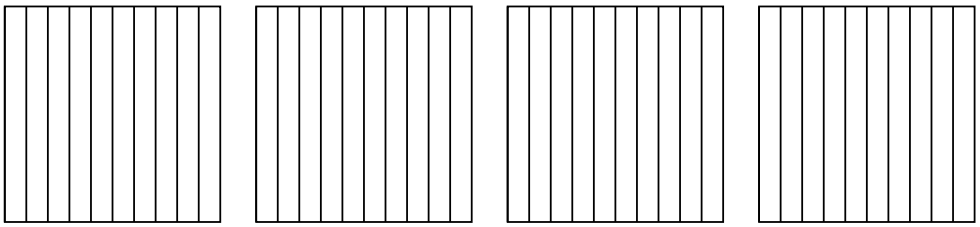

$4 \times 0.7 =$

Respuestas

1. _____
2. _____
3. _____
4. _____
5. _____
6. _____

1-6	83	67	50	33	17	0

Usa el modelo visual para resolver cada problema.

1)

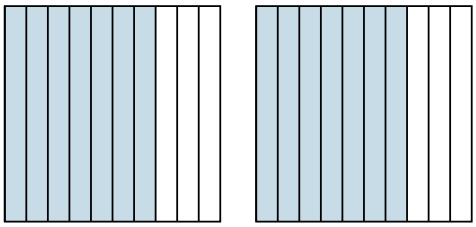

$2 \times 0.7 =$

2)

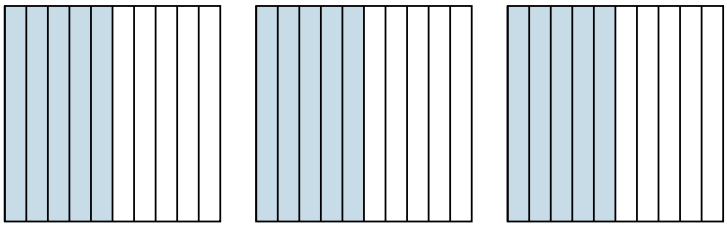

$3 \times 0.5 =$

3)

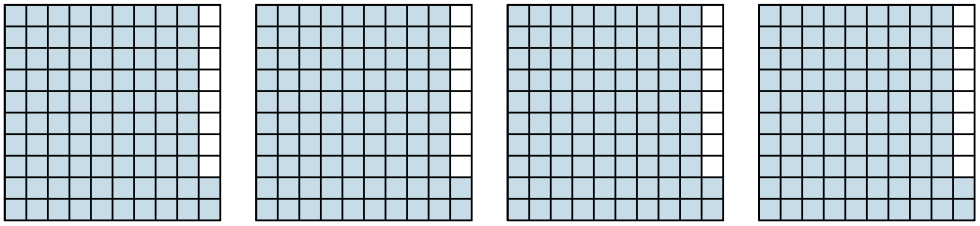

$4 \times 0.92 =$

4)

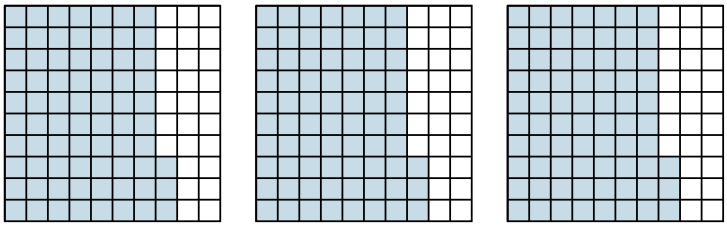

$3 \times 0.73 =$

5)

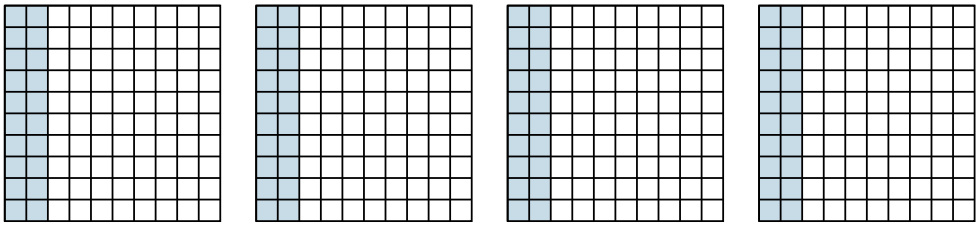

$4 \times 0.20 =$

6)

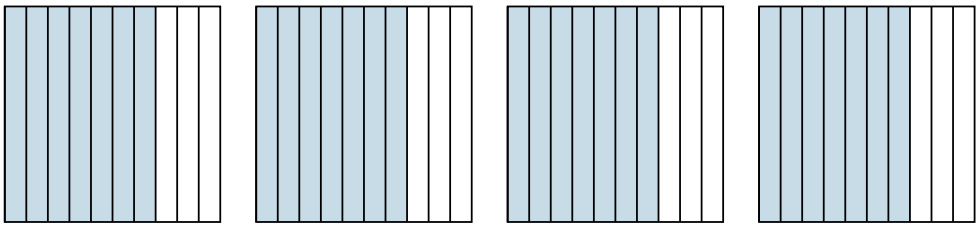

$4 \times 0.7 =$

Respuestas

1. $^{14}/_{10} = 1.4$
2. $^{15}/_{10} = 1.5$
3. $^{368}/_{100} = 3.68$
4. $^{219}/_{100} = 2.19$
5. $^{80}/_{100} = 0.8$
6. $^{28}/_{10} = 2.8$

1-6	83	67	50	33	17	0

Multiplicando Decimales (Visualmente) Nombre:

Usa el modelo visual para resolver cada problema.

1)

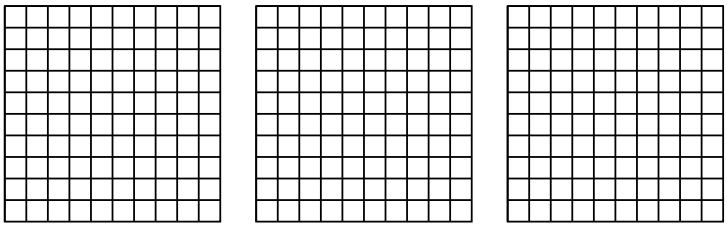

$3 \times 0.18 =$

2)

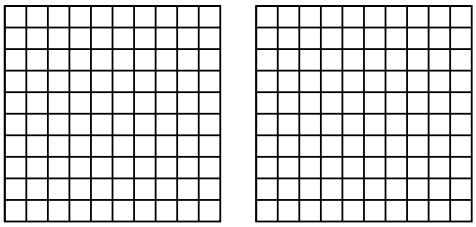

$2 \times 0.53 =$

3)

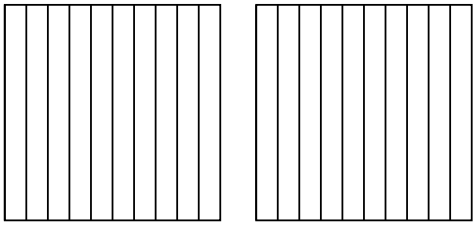

$2 \times 0.4 =$

4)

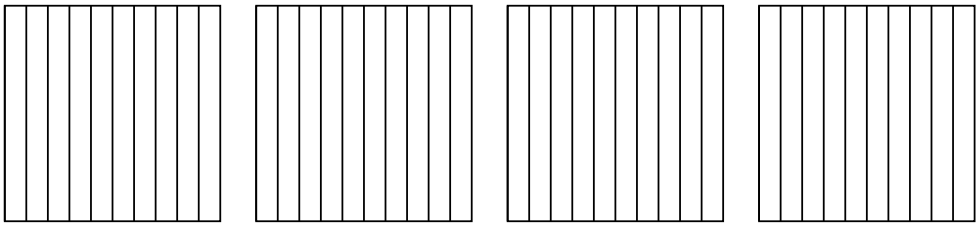

$4 \times 0.7 =$

5)

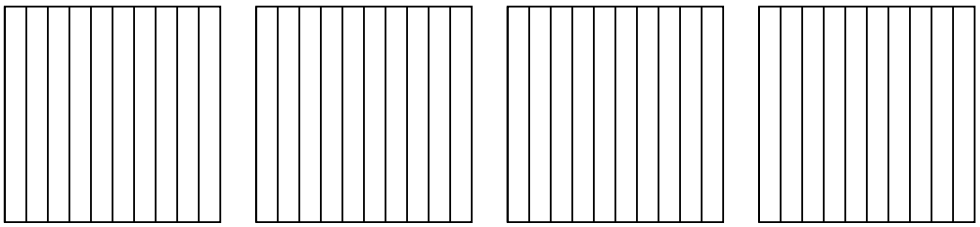

$4 \times 0.8 =$

6)

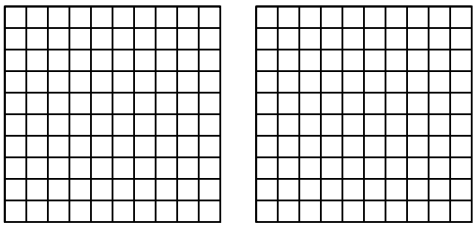

$2 \times 0.38 =$

Respuestas

1. _____
2. _____
3. _____
4. _____
5. _____
6. _____

1-6	83	67	50	33	17	0

Usa el modelo visual para resolver cada problema.

1)

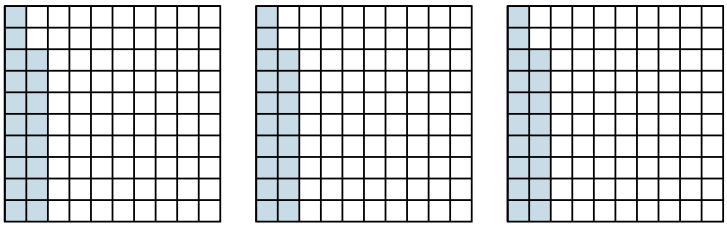

$3 \times 0.18 =$

2)

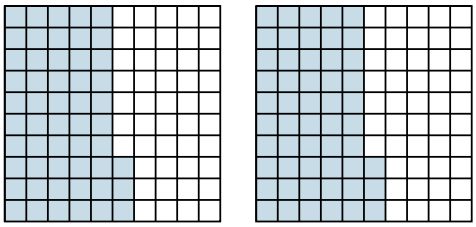

$2 \times 0.53 =$

3)

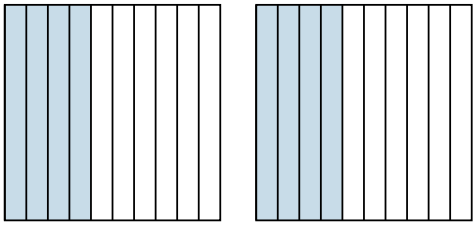

$2 \times 0.4 =$

4)

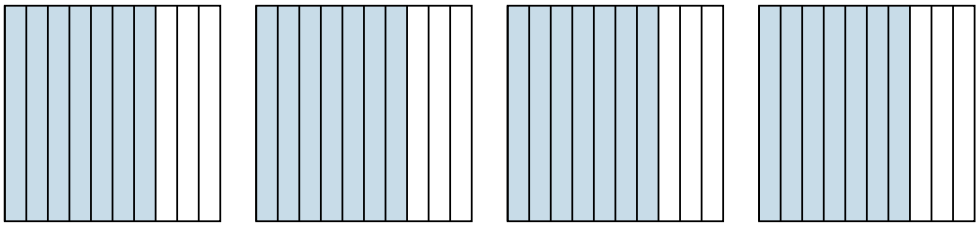

$4 \times 0.7 =$

5)

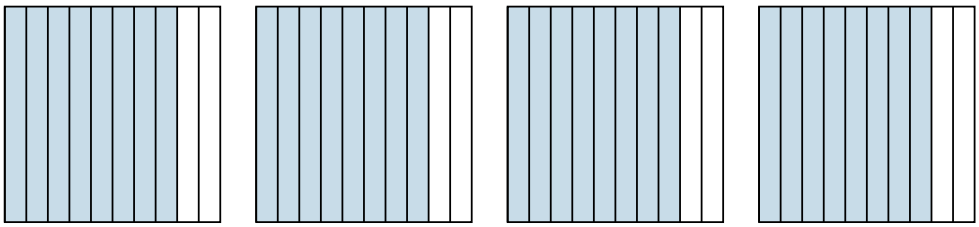

$4 \times 0.8 =$

6)

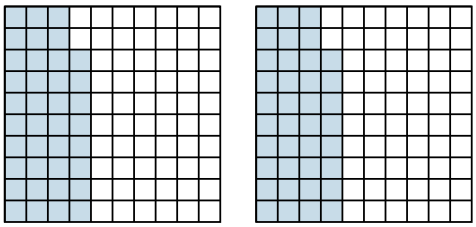

$2 \times 0.38 =$

Respuestas

1. $^{54}/_{100} = 0.54$
2. $^{106}/_{100} = 1.06$
3. $^{8}/_{10} = 0.8$
4. $^{28}/_{10} = 2.8$
5. $^{32}/_{10} = 3.2$
6. $^{76}/_{100} = 0.76$

1-6	83	67	50	33	17	0