Multiplicando Decimales (Visualmente)

Nombre:

Usa el modelo visual para resolver cada problema.

1) $0.5 \times 0.7 =$

2) $0.7 \times 0.5 =$

3) $0.1 \times 0.4 =$

4) $0.7 \times 0.9 =$

5) $0.1 \times 0.7 =$

6) $0.9 \times 0.8 =$

7) $0.7 \times 0.2 =$

8) $0.8 \times 0.7 =$

9) $0.8 \times 0.2 =$

10) $0.8 \times 0.8 =$

11) $0.3 \times 0.5 =$

12) $0.6 \times 0.6 =$

13) $0.2 \times 0.2 =$

14) $0.1 \times 0.6 =$

15) $0.6 \times 0.8 =$

Respuestas

1. _____
2. _____
3. _____
4. _____
5. _____
6. _____
7. _____
8. _____
9. _____
10. _____
11. _____
12. _____
13. _____
14. _____
15. _____

1-10	93	87	80	73	67	60	53	47	40	33
11-15	27	20	13	7	0					

Usa el modelo visual para resolver cada problema.

1)

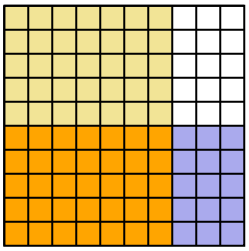

$0.5 \times 0.7 =$

2)

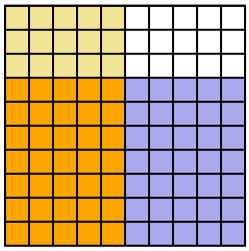

$0.7 \times 0.5 =$

3)

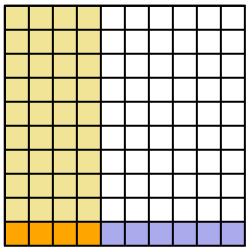

$0.1 \times 0.4 =$

4)

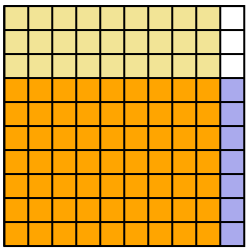

$0.7 \times 0.9 =$

5)

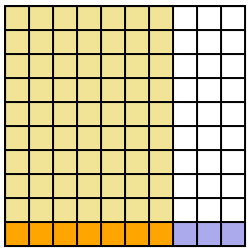

$0.1 \times 0.7 =$

6)

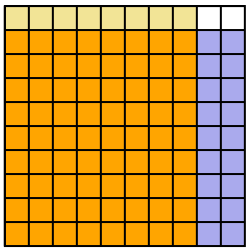

$0.9 \times 0.8 =$

7)

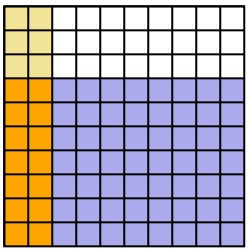

$0.7 \times 0.2 =$

8)

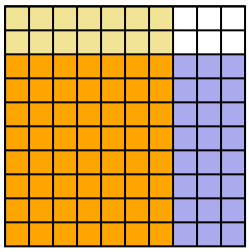

$0.8 \times 0.7 =$

9)

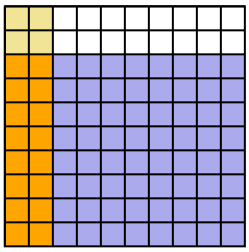

$0.8 \times 0.2 =$

10)

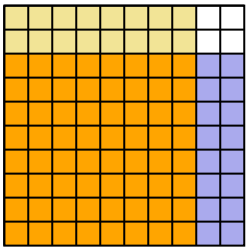

$0.8 \times 0.8 =$

11)

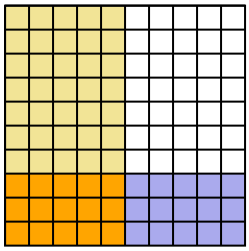

$0.3 \times 0.5 =$

12)

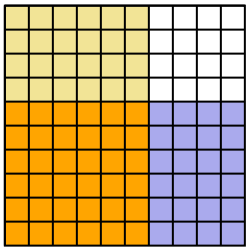

$0.6 \times 0.6 =$

13)

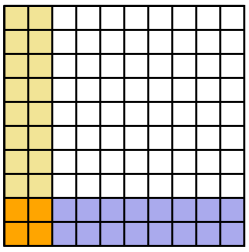

$0.2 \times 0.2 =$

14)

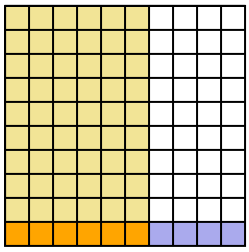

$0.1 \times 0.6 =$

15)

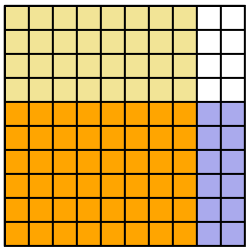

$0.6 \times 0.8 =$

Respuestas

1. $^{35}/_{100} = 0.35$
2. $^{35}/_{100} = 0.35$
3. $^{4}/_{100} = 0.04$
4. $^{63}/_{100} = 0.63$
5. $^{7}/_{100} = 0.07$
6. $^{72}/_{100} = 0.72$
7. $^{14}/_{100} = 0.14$
8. $^{56}/_{100} = 0.56$
9. $^{16}/_{100} = 0.16$
10. $^{64}/_{100} = 0.64$
11. $^{15}/_{100} = 0.15$
12. $^{36}/_{100} = 0.36$
13. $^{4}/_{100} = 0.04$
14. $^{6}/_{100} = 0.06$
15. $^{48}/_{100} = 0.48$

1-10	93	87	80	73	67	60	53	47	40	33
11-15	27	20	13	7	0					