Comparando fracciones. Nombre:

Determina cuál fracción va en medio para hacer verdadera la comparación.

1) $^1/_8$ < ? < $^1/_4$

$^1/_6$ $^3/_4$

$^5/_6$ $^5/_8$

2) $^1/_4$ < ? < $^5/_8$

$^5/_6$ $^1/_6$

$^3/_4$ $^2/_4$

3) $^2/_8$ < ? < $^3/_8$

$^5/_8$ $^2/_6$

$^5/_6$ $^7/_8$

4) $^2/_6$ < ? < $^4/_6$

$^1/_2$ $^1/_6$

$^3/_4$ $^1/_4$

5) $^2/_8$ < ? < $^4/_8$

$^4/_6$ $^3/_4$

$^1/_8$ $^3/_8$

6) $^2/_6$ < ? < $^3/_4$

$^1/_6$ $^5/_6$

$^4/_8$ $^2/_8$

7) $^1/_4$ < ? < $^2/_4$

$^2/_6$ $^5/_6$

$^2/_3$ $^1/_8$

8) $^4/_8$ < ? < $^5/_6$

$^2/_8$ $^7/_8$

$^6/_8$ $^1/_3$

9) $^4/_6$ < ? < $^5/_6$

$^1/_3$ $^3/_4$ $^1/_6$ $^4/_8$

10) $^1/_3$ < ? < $^4/_6$

$^2/_4$ $^2/_8$ $^7/_8$ $^1/_6$

Respuestas

1. _____
2. _____
3. _____
4. _____
5. _____
6. _____
7. _____
8. _____
9. _____
10. _____

1-10	90	80	70	60	50	40	30	20	10	0

Comparando fracciones. Nombre: **Clave De Respuestas**

Determina cuál fracción va en medio para hacer verdadera la comparación.

1) $\frac{1}{8}$ < ? < $\frac{1}{4}$

$\frac{1}{6}$ $\frac{3}{4}$ $\frac{5}{6}$ $\frac{5}{8}$

2) $\frac{1}{4}$ < ? < $\frac{5}{8}$

$\frac{5}{6}$ $\frac{1}{6}$ $\frac{3}{4}$ $\frac{2}{4}$

3) $\frac{2}{8}$ < ? < $\frac{3}{8}$

$\frac{5}{8}$ $\frac{2}{6}$ $\frac{5}{6}$ $\frac{7}{8}$

4) $\frac{2}{6}$ < ? < $\frac{4}{6}$

$\frac{1}{2}$ $\frac{1}{6}$ $\frac{3}{4}$ $\frac{1}{4}$

5) $\frac{2}{8}$ < ? < $\frac{4}{8}$

$\frac{4}{6}$ $\frac{3}{4}$ $\frac{1}{8}$ $\frac{3}{8}$

6) $\frac{2}{6}$ < ? < $\frac{3}{4}$

$\frac{1}{6}$ $\frac{5}{6}$ $\frac{4}{8}$ $\frac{2}{8}$

7) $\frac{1}{4}$ < ? < $\frac{2}{4}$

$\frac{2}{6}$ $\frac{5}{6}$ $\frac{2}{3}$ $\frac{1}{8}$

8) $\frac{4}{8}$ < ? < $\frac{5}{6}$

$\frac{2}{8}$ $\frac{7}{8}$ $\frac{6}{8}$ $\frac{1}{3}$

9) $\frac{4}{6}$ < ? < $\frac{5}{6}$

$\frac{1}{3}$ $\frac{3}{4}$ $\frac{1}{6}$ $\frac{4}{8}$

10) $\frac{1}{3}$ < ? < $\frac{4}{6}$

$\frac{2}{4}$ $\frac{2}{8}$ $\frac{7}{8}$ $\frac{1}{6}$

Respuestas

1. $\frac{1}{6}$
2. $\frac{2}{4}$
3. $\frac{2}{6}$
4. $\frac{1}{2}$
5. $\frac{3}{8}$
6. $\frac{4}{8}$
7. $\frac{2}{6}$
8. $\frac{6}{8}$
9. $\frac{3}{4}$
10. $\frac{2}{4}$

1-10	90	80	70	60	50	40	30	20	10	0