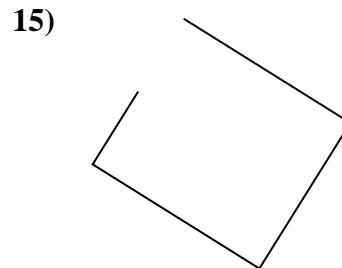
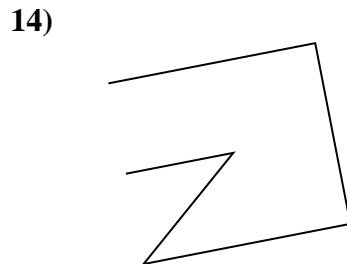

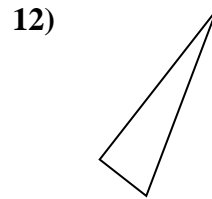
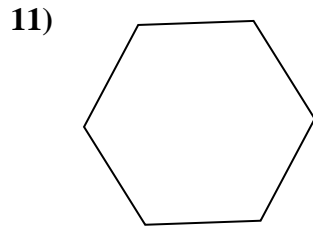
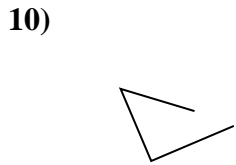
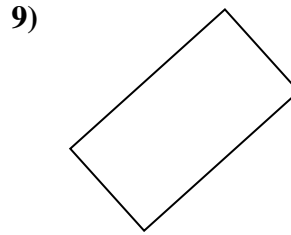
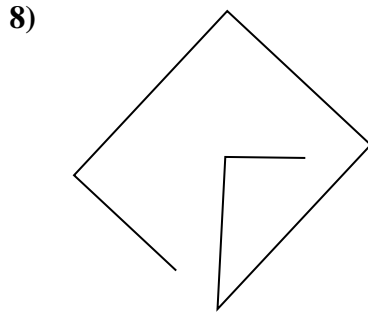

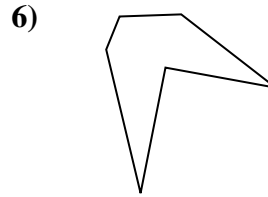
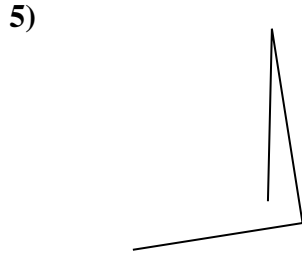
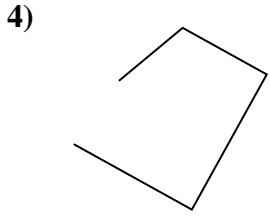
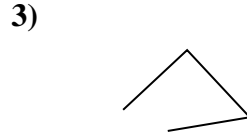
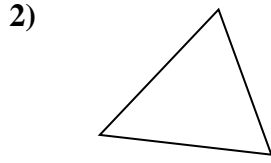





Determinar si la forma mostrada es un 'Triángulo', 'Cuadrado', 'Rectángulo', 'Hexágono' u 'Otro'.

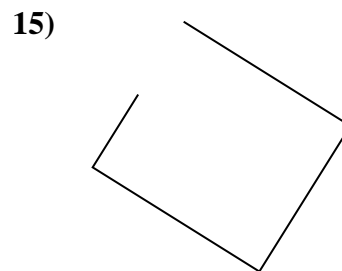
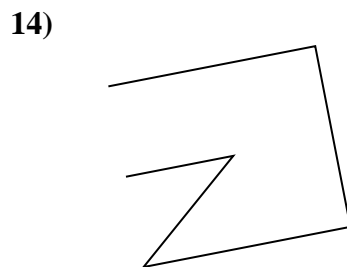

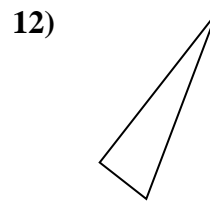
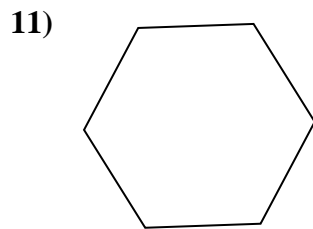
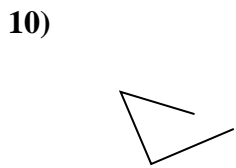
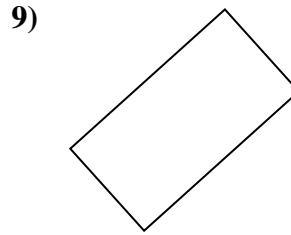
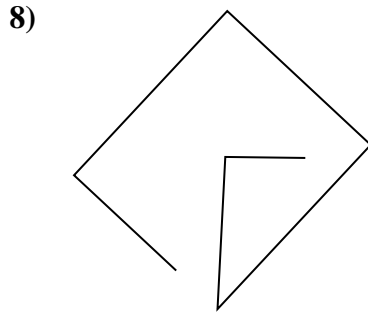

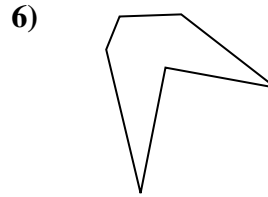
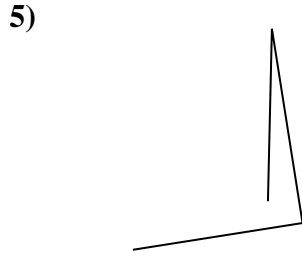
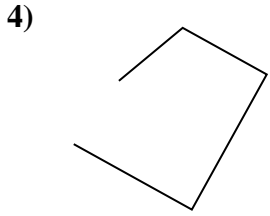
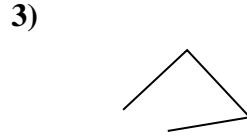
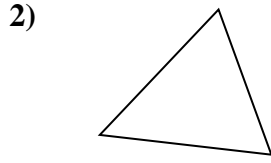



Respuestas

1. _____
2. _____
3. _____
4. _____
5. _____
6. _____
7. _____
8. _____
9. _____
10. _____
11. _____
12. _____
13. _____
14. _____
15. _____



Determinar si la forma mostrada es un 'Triángulo', 'Cuadrado', 'Rectángulo', 'Hexágono' u 'Otro'.



Respuestas

1. hexágono

2. triangle

3. Otra

4. Otra

5. Otra

6. hexágono

7. Otra

8. Otra

9. rectangle

10. Otra

11. hexágono

12. triangle

13. rectangle

14. Otra

15. Otra