Determinación del valor decimal con bloques

Nombre:

Utilice el bloque de la izquierda para encontrar el valor del conjunto de bloques de la derecha.

1) 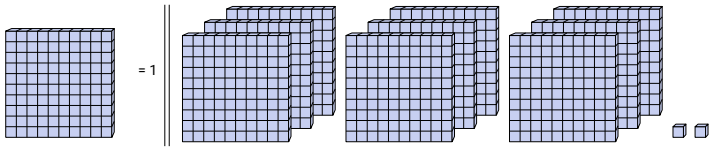

2) 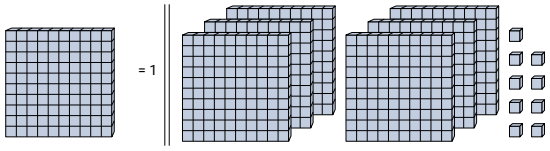

3) 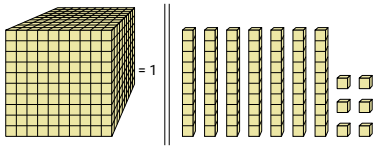

4) 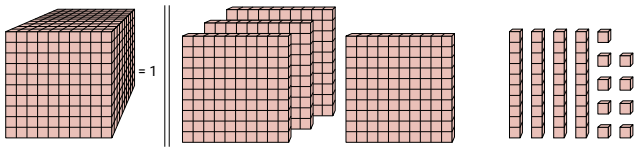

5) 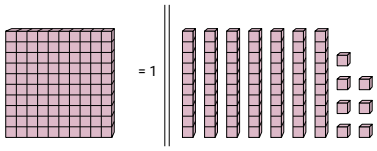

6) 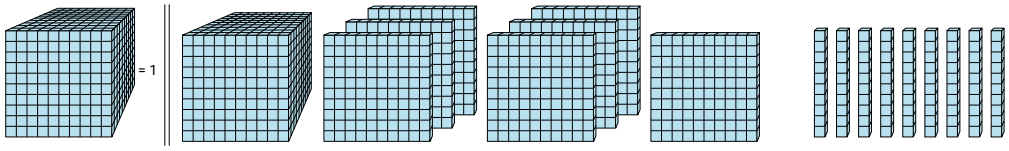

7) 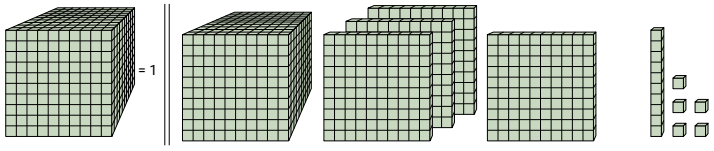

8) 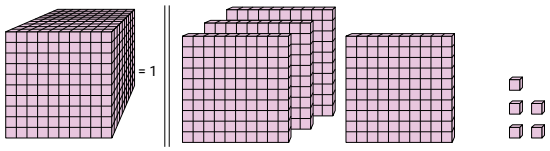

9) 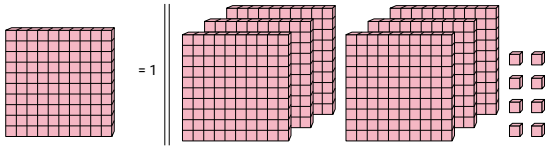

10) 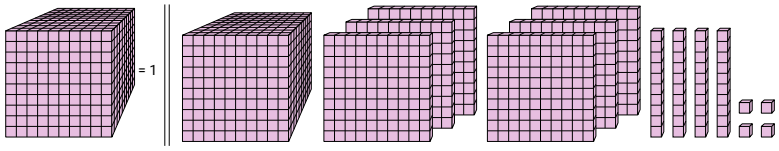

Respuestas

1. _____
2. _____
3. _____
4. _____
5. _____
6. _____
7. _____
8. _____
9. _____
10. _____

1-10	90	80	70	60	50	40	30	20	10	0

Determinación del valor decimal con bloques

Nombre: **Clave De Respuestas**

Utilice el bloque de la izquierda para encontrar el valor del conjunto de bloques de la derecha.

1) 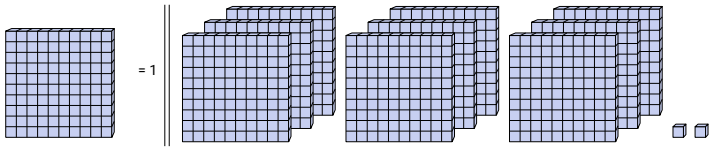

2) 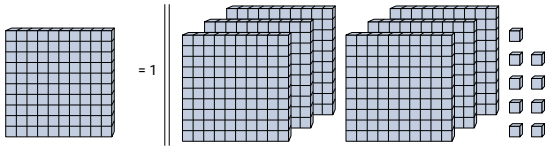

3) 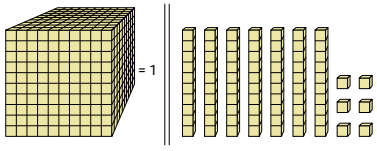

4) 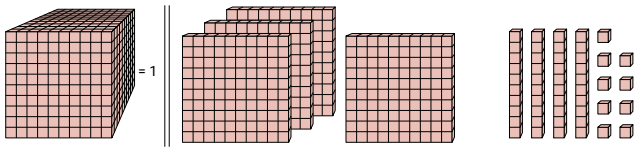

5) 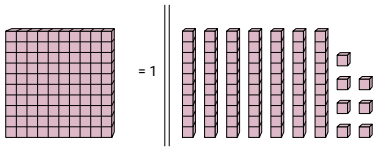

6) 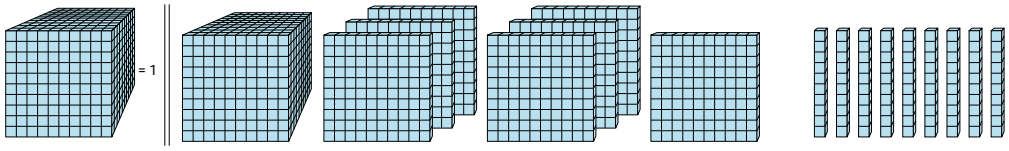

7) 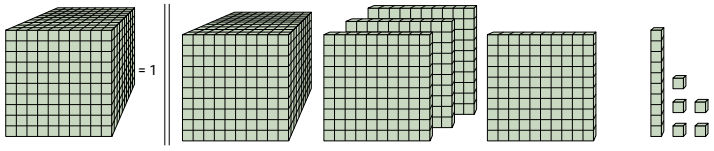

8) 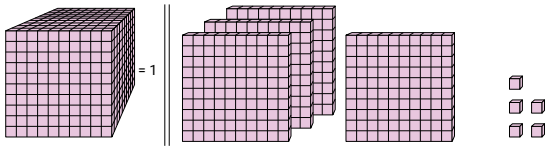

9) 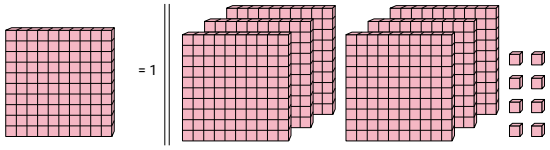

10) 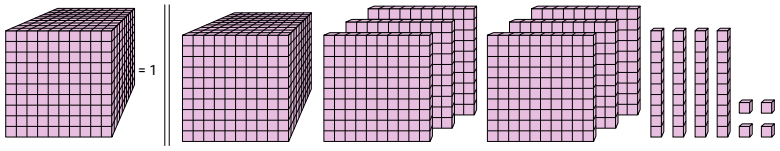

Respuestas

1. 9.02
2. 6.09
3. 0.076
4. 0.449
5. 0.77
6. 1.79
7. 1.415
8. 0.405
9. 6.08
10. 1.644